Fraction of an amount – find the whole

1

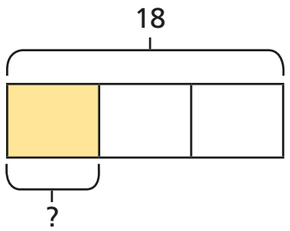

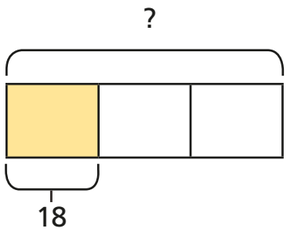

Complete the calculations.

$\frac{1}{3}$ of 18 = ☐

$\frac{1}{3}$ of ☐ = 18

What is the same about the calculations?

What is different?

2

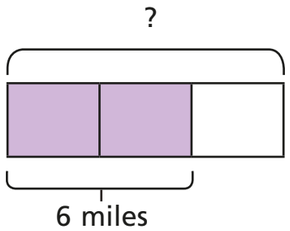

a) Mr Hall walked $\frac{2}{3}$ of the way from his house to work.

He walked 6 miles.

How far is it in total from his house to work?

☐

b)

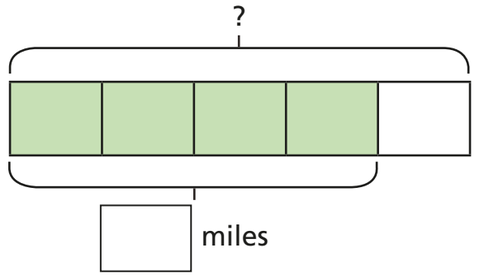

Jenny cycled $\frac{4}{5}$ of the way from her house to work.

She cycled 16 miles.

How far is it in total from her house to work?

☐

3 Calculate the missing wholes.

a)

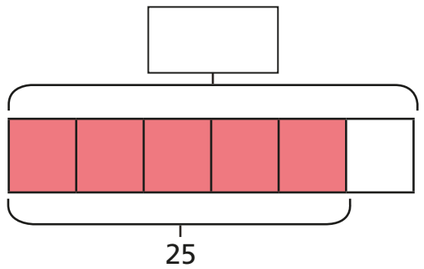

c)

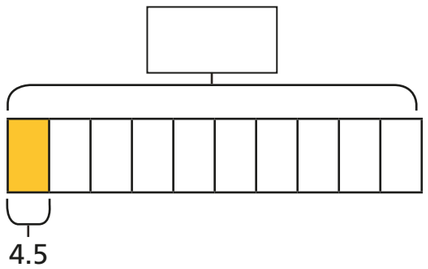

b)

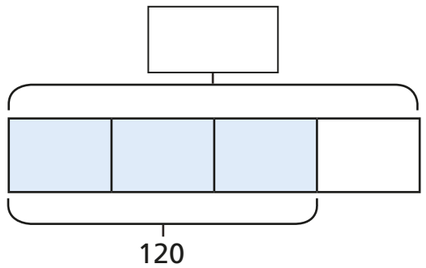

d)

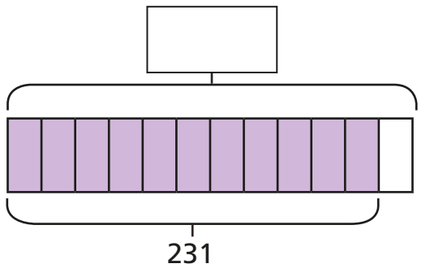

© White Rose Maths 2019

”

—
•

•, •

—
,

—
•

•, •

—
,

—

•

•• —
,

—

•

•, • ——
,,

…

†	‡	”	ˆ

…

,

•

†	
‡	,
”	
ˆ	
…	